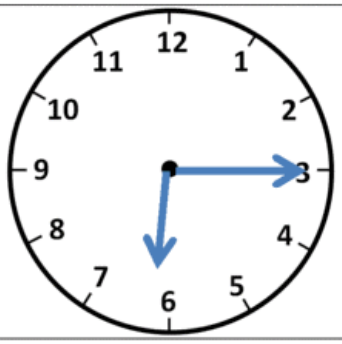	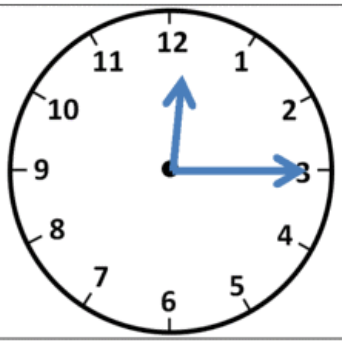	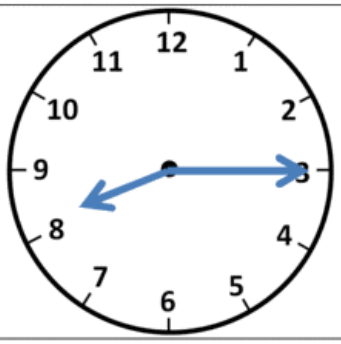
Quarter past ___	Quarter past ___	Quarter past ___
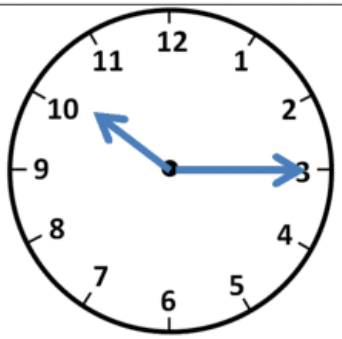	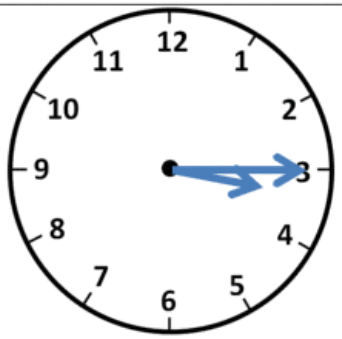	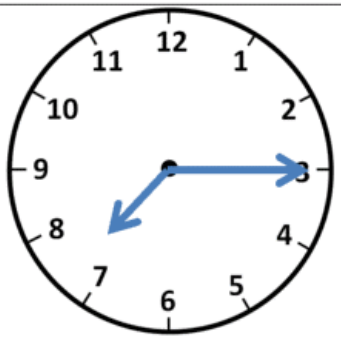
Quarter past ___	Quarter past ___	Quarter past ___

What's the time?

Draw hands on the clocks to show the time. Remember to draw a short hand to show hours and a long hand to show minutes. Try to point the hands as accurately as you can.

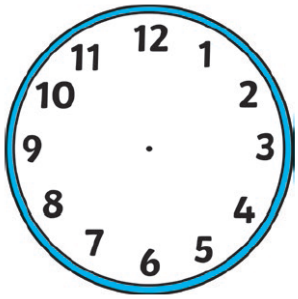

quarter past 2

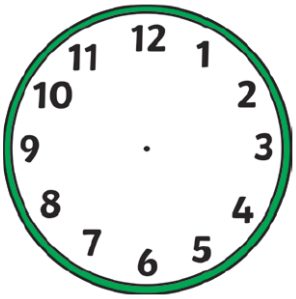

quarter past 5

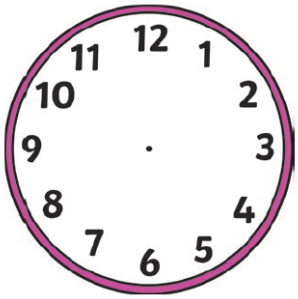

quarter past 10

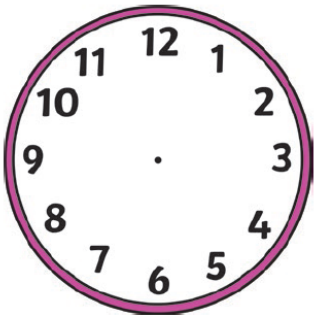

quarter past 8

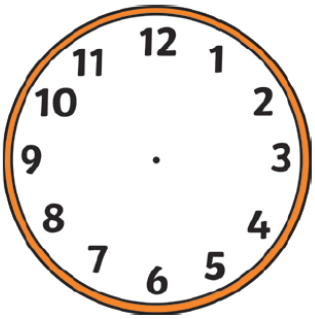

quarter past 12

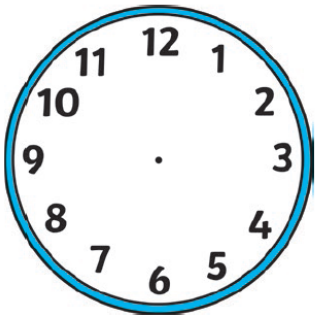

quarter past 3