Y2 Weekly maths activities- Wk beginning 29th June 2020

Thursday

Year 2 Maths Activity Mat

④

Section 1

There are 16 cars in a car park.

$\frac{1}{4}$ of them are white. How many are not white?

Section 2

Put these numbers in order, smallest to largest:

82 28 18 48 89

Section 3

This table shows the number of girls and boys who have pets, in Class 2A. Show the numbers as a tally.

Pet	Girls	Tally	Boys	Tally
Dog	13		10	
Cat	5		7	
Rabbit	2		1	

Section 4

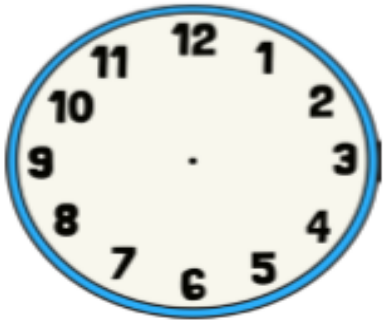

Draw the hands on the clock to show this time:

Quarter past 7

Section 5

What 2D shape is at the ends of a cylinder?

.....

Section 6

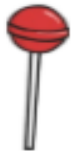

I have a pound coin.

I buy a lolly for 25p.

How much change will I be given?

Which coins could I be given in change?

Section 7

Fill in the missing numbers:

4 x 2 = 10 - ☐ 15 ÷ 3 = 15 - ☐

Section 8

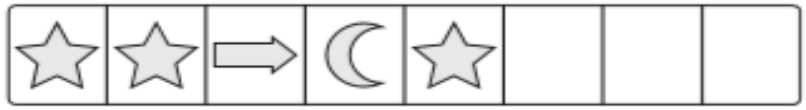

What 2 shapes will come next in the pattern?

Y2 Weekly maths activities- Wk beginning 29th June 2020

Year 2 Maths Activity Mat: 4

Answers

Section 1

There are 16 cars in a car park.

$\frac{1}{4}$ of them are white. How many are not white?

12

Section 2

Put these numbers in order, smallest to largest:

82 28 18 48 89

18	**28**	**48**	**82**	**89**

Section 3

This table shows the number of girls and boys who have pets, in Class 2A. Show the numbers as a tally.

Pet	Girls	Tally	Boys	Tally
Dog	13	𝍸 𝍸 |||	10	𝍸 𝍸
Cat	5	𝍸	7	𝍸 ||
Rabbit	2	||	1	||

Section 4

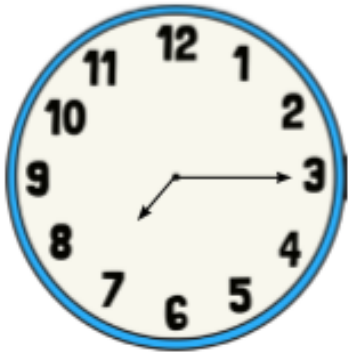

Draw the hands on the clock to show this time:

Quarter past 7

Section 5

What 2D shape is at the ends of a cylinder?

circle

Section 6

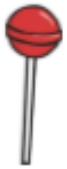

I have a pound coin.

I buy a lolly for 25p.

How much change will I be given?

Which coins could I be given in change?

75p change.
E.g. 50p, 20p, 5p

Section 7

Fill in the missing numbers:

4 x 2 = 10 - **2**

15 ÷ 3 = 15 - **10**

Section 8

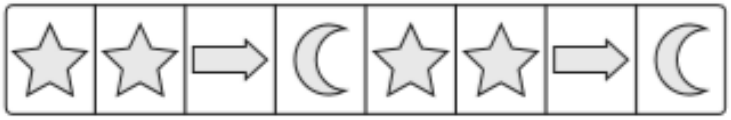

What 2 shapes will come next in the pattern?

Y2 Weekly maths activities- Wk beginning 29th June 2020