Y2 Weekly maths activities- Wk beginning 29th June 2020

Wednesday

Year 2 Maths Activity Mat

③

Section 1

Fill in the missing boxes.

2 x 6 = ☐

6 x 2 = ☐

☐ ÷ 2 = 6

Write the last division number sentence in the pattern:

☐ ÷ ☐ = ☐

Section 2

I think of a number.

I double it.

I subtract 4.

My answer is 8

Want was the number I was thinking of?

☐

Section 3

What number would the arrow be pointing to?

0 20 40 60

☐

Section 4

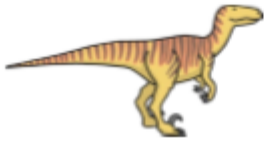

Kalim is saving up to buy a toy Velociraptor. He needs £24. He has £12. How much more does he need to save?

☐

Section 5

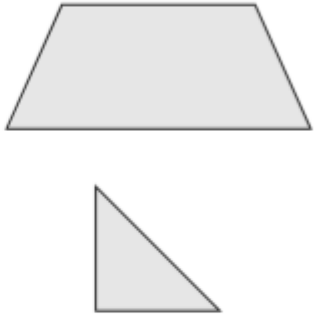

Draw a line of symmetry on each shape.

Section 6

Put a circle around all the words that mean +

minus subtract total multiply sum of less than altogether add plus divide equal

Section 7

A gardener plants 5 rows of daffodil bulbs, and plants 6 in each row. How many daffodils will they have?

☐

Section 8

Name 3 things you might see which are the shape of a cuboid.

Y2 Weekly maths activities- Wk beginning 29th June 2020

Year 2 Maths Activity Mat: 3

Answers

Section 1

Fill in the missing boxes.

2 x 6 = **12**

6 x 2 = **12**

12 ÷ 2 = 6

Write the last division number sentence in the pattern:

12 ÷ **6** = **2**

Section 2

I think of a number.

I double it.

I subtract 4.

My answer is 8

Want was the number I was thinking of?

6

Section 3

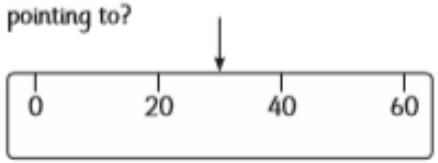

What number would the arrow be pointing to?

30

Section 4

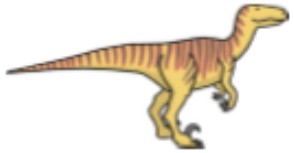

Kalim is saving up to buy a toy Velociraptor. He needs £24. He has £12. How much more does he need to save?

£12

Section 5

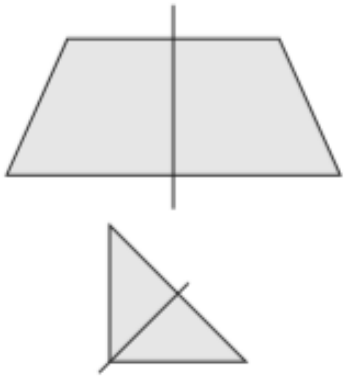

Draw a line of symmetry on each shape.

Section 6

Put a circle around all the words that mean +

minus

subtract

total

multiply

sum of

less than

altogether

add

plus

divide

equal

Section 7

A gardener plants 5 rows of daffodil bulbs, and plants 6 in each row. How many daffodils will they have?

30

Section 8

Name 3 things you might see which are the shape of a cuboid.

Accept any 3 appropriate answers

Y2 Weekly maths activities- Wk beginning 29th June 2020