Y2 Weekly maths activities- Wk beginning 29th June 2020

Monday

Year 2 Maths Activity Mat

①

Section 1

Find the missing numbers:

25 + ☐ = 100

☐ + 52 = 100

Section 2

What's my number?

? ? ? ?

I have 2 digits.

I am even.

My tens digit is half of 16.

My ones digit is between 3 and 6.

Section 3

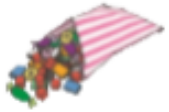

I have 42 sweets and I share them between my 2 friends. How many will they each have?

Section 4

Make £2.30 using the fewest number of coins.

Section 5

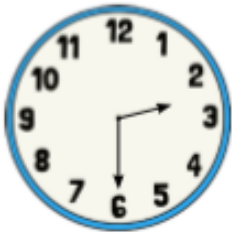

What time is the clock showing?

Section 6

Write these numbers in words:

251

310

446

Section 7

Write down 2 facts about triangles.

Section 8

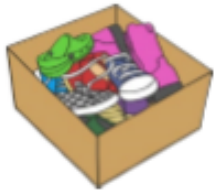

I have 12 shoes. I want to put each pair into its own box. How many boxes will I need?

Y2 Weekly maths activities- Wk beginning 29th June 2020

Year 2 Maths Activity Mat: 1

Answers

Section 1

Find the missing numbers:

25 + **75** = 100

48 + 52 = 100

Section 2

What's my number?

? ? ? ?

I have 2 digits.

I am even.

My tens digit is half of 16.

My ones digit is between 3 and 6.

84

Section 3

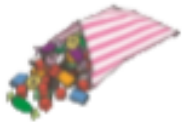

I have 42 sweets and I share them between my 2 friends. How many will they each have?

21

Section 4

Make £2.30 using the fewest number of coins.

£2, 20p, 10p

Section 5

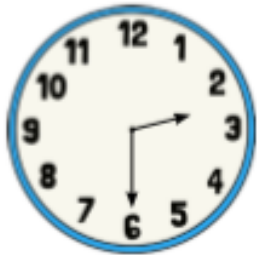

What time is the clock showing?

2.30/half past 2

Section 6

Write these numbers in words:

251

Two hundred and fifty-one

310

Three hundred and ten

446

Four hundred and forty-six

Section 7

Write down 2 facts about triangles.

Accept any 2 accurate facts

about triangles

e.g. they have 3 corners;

they have 3 sides

Section 8

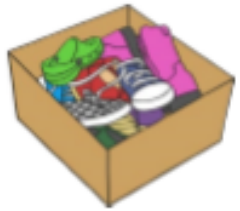

I have 12 shoes. I want to put each pair into its own box. How many boxes will I need?

6

Y2 Weekly maths activities- Wk beginning 29th June 2020

Tuesday

Year 2 Maths Activity Mat

②

Section 1

Use the correct sign **< or >** to make these true:

15 ☐ 20 13 ☐ 8

Section 2

What are the missing numbers?

0	5	10			25	30	

Section 3

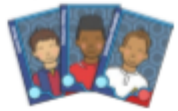

Billy has 34 football cards. Max has 22 more. How many cards has Max got?

☐

Section 4

Which number is the odd one out? Explain how you know.

18 **26** **15** **82** **74**

.....

.....

Section 6

Dance class starts at half past 9. It takes half an hour to get there. What time does Kim need to set off, to get there on time?

☐

Section 7

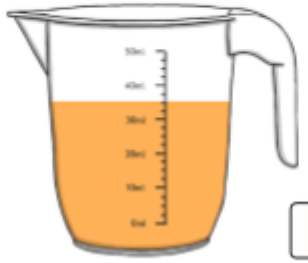

How much juice is in the jug?

☐

Section 8

Are these correct? If not, can you make them right?

12 + 52 = 74

106 – 13 = 91

48 – 15 = 33

Section 5

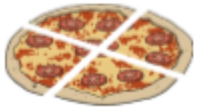

Kate eats $\frac{1}{4}$ of a pizza. What fraction of the pizza is left?

☐

Y2 Weekly maths activities- Wk beginning 29th June 2020

Year 2 Maths Activity Mat: 2

Answers

Section 1

Use the correct sign **< or >** to make these true:

15 [<] 20 13 [>] 8

Section 2

What are the missing numbers?

0	5	10	**15**	**20**	25	30	**35**

Section 3

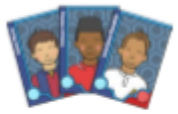

Billy has 34 football cards. Max has 22 more. How many cards has Max got?

56

Section 4

Which number is the odd one out? Explain how you know.

18 **26** **15** **82** **74**

15 because it is an odd number.

Section 6

Dance class starts at half past 9. It takes half an hour to get there. What time does Kim need to set off, to get there on time?

9 o'clock

Section 5

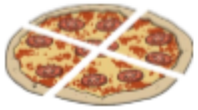

Kate eats $\frac{1}{4}$ of a pizza. What fraction of the pizza is left?

$\frac{3}{4}$

Section 7

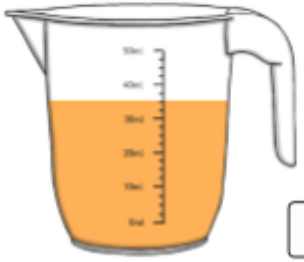

How much juice is in the jug?

35ml

Section 8

Are these correct? If not, can you make them right?

12 + 52 = 74

No, 12 + 52 = 64

106 – 13 = 91

No, 106 - 13 = 93

48 – 15 = 33

Yes