Name: Date:

Key Stage 2 Maths Practice Reasoning:
Read, Write and Convert 12 Hour Times

1. Convert the following times on these analogue clocks to digital time on a 12 hour clock.

a)

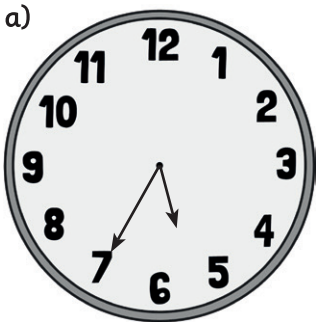

:

b)

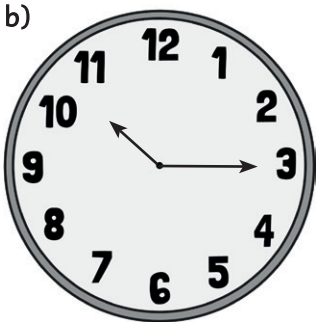

:

c)

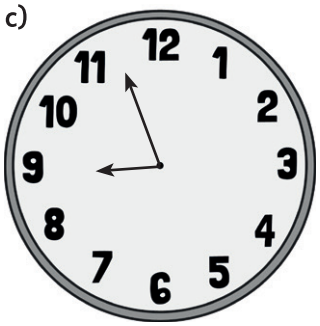

:

d)

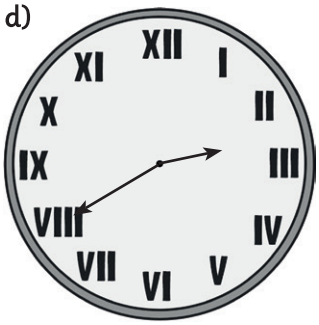

:

e)

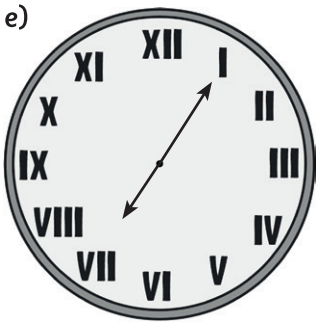

:

f)

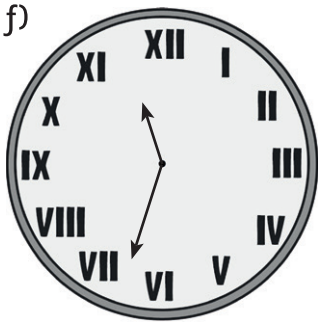

:

g)

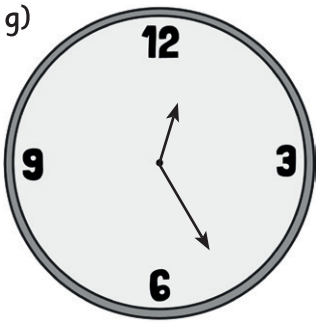

:

h)

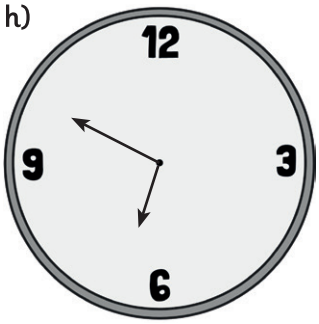

:

i)

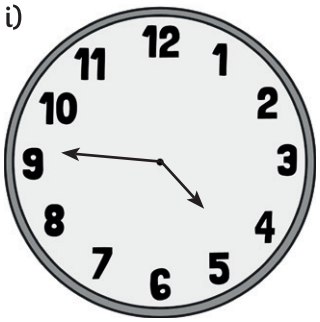

:

©twinkl.co.uk. You may photocopy this page.

2. Draw the following times on these clock faces.

a)

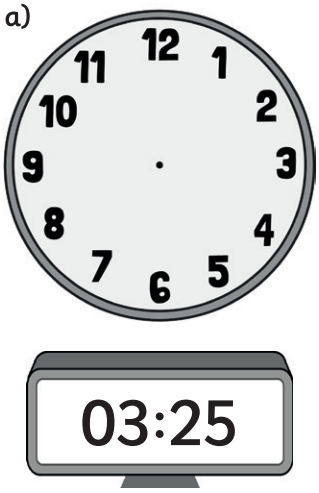

b)

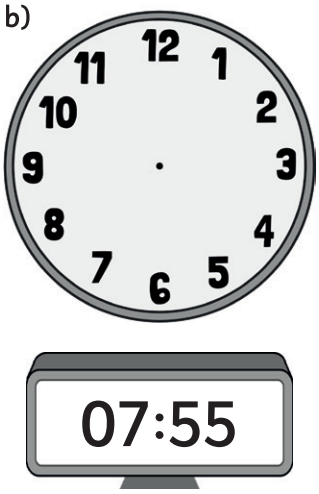

c)

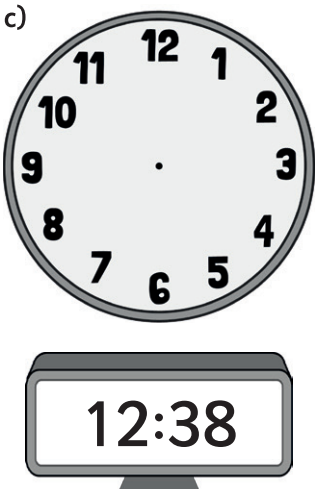

d)

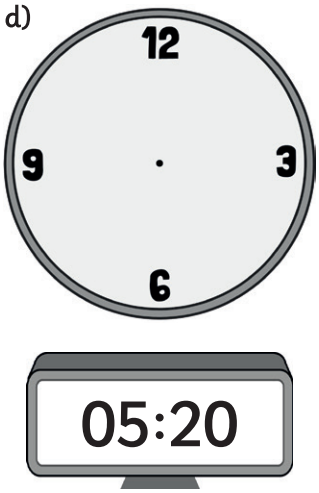

e)

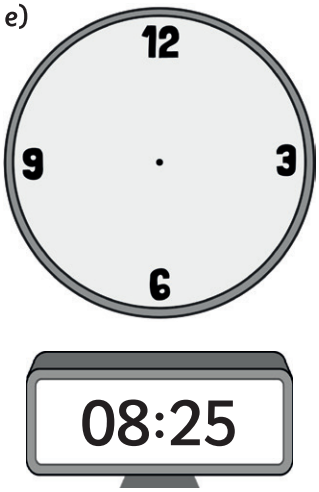

f)

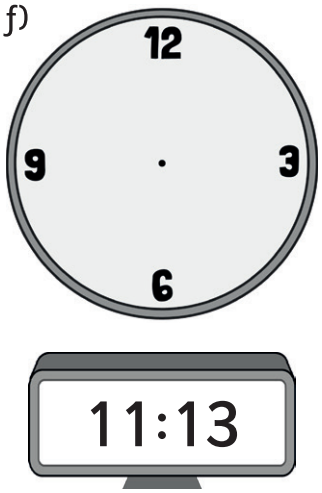

©twinkl.co.uk. You may photocopy this page.

Answer Sheet: Key Stage 2 Maths Practice Reasoning:
Read, Write and Convert 12 Hour Times

question	answer	notes
1.		
a	**05:35**	
b	**10:15**	
c	**08:57**	
d	**02:40**	
e	**07:05**	
f	**11:33**	
g	**12:25**	
h	**06:50**	
i	**04:46**	
2.		
a	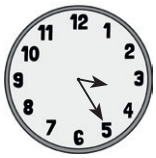	
b	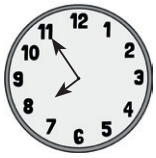	
c	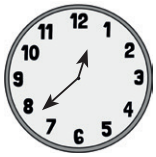	
d	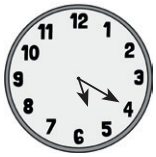	
e	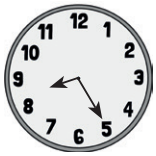	
f	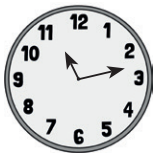	

©twinkl.co.uk. You may photocopy this page.